Basic Math

Math

2

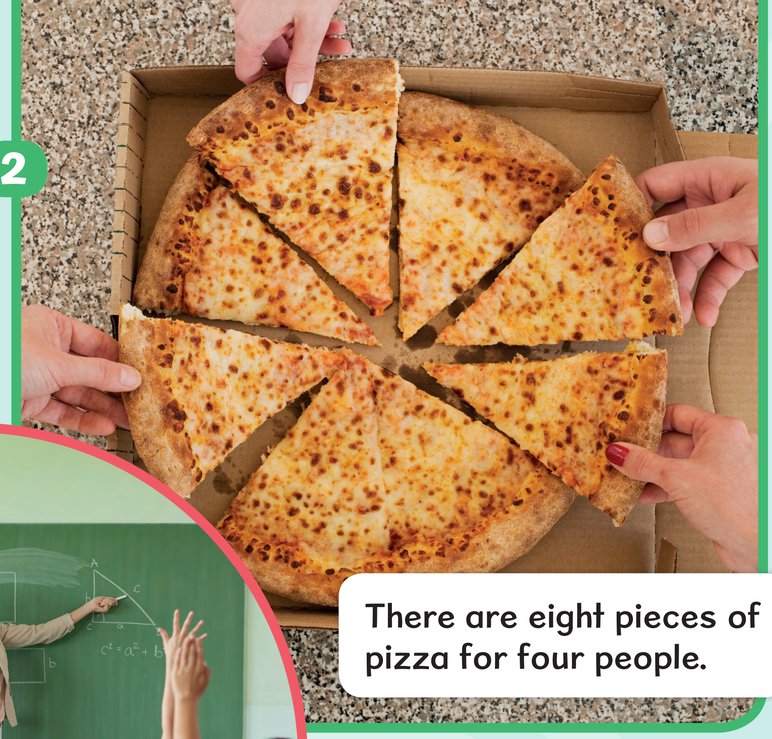

There are eight pieces of pizza for four people.

1

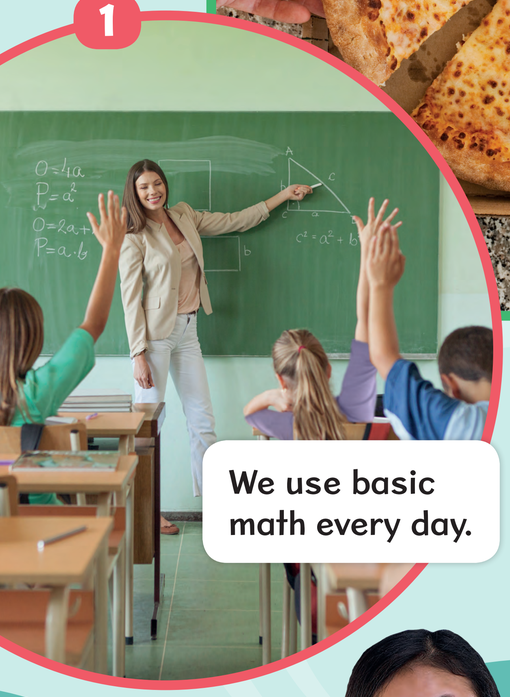

We use basic math every day.

3

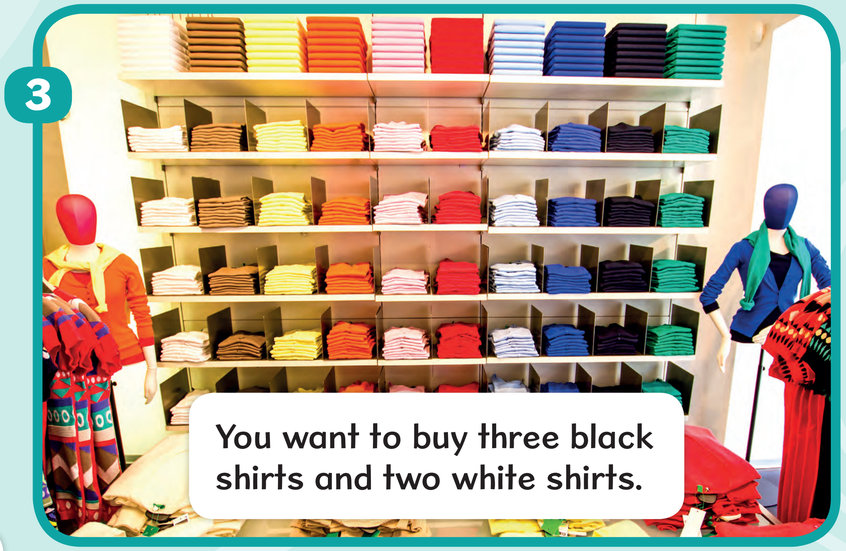

You want to buy three black shirts and two white shirts.

4

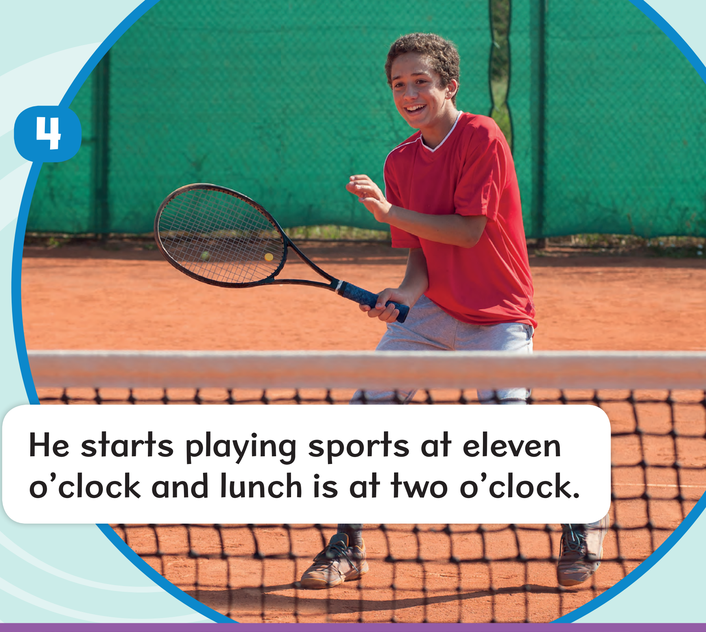

He starts playing sports at eleven o'clock and lunch is at two o'clock.

5

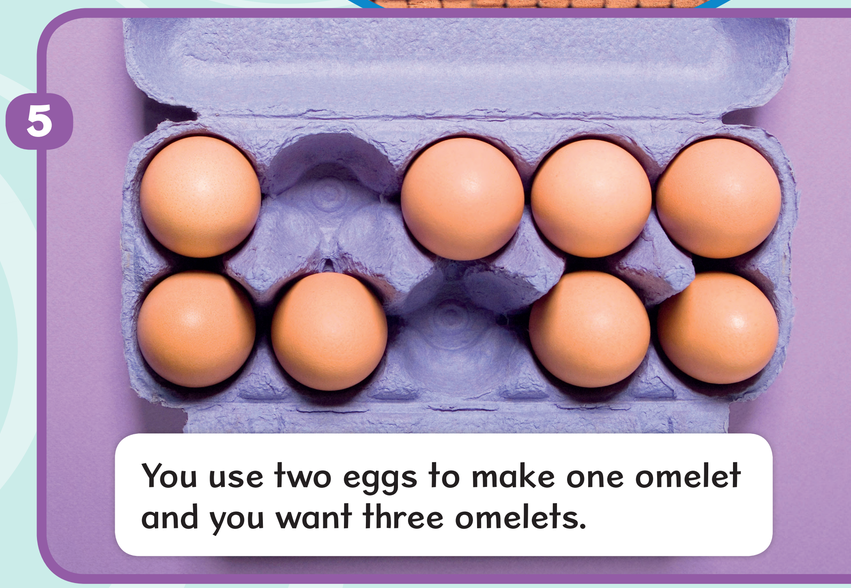

You use two eggs to make one omelet and you want three omelets.

6

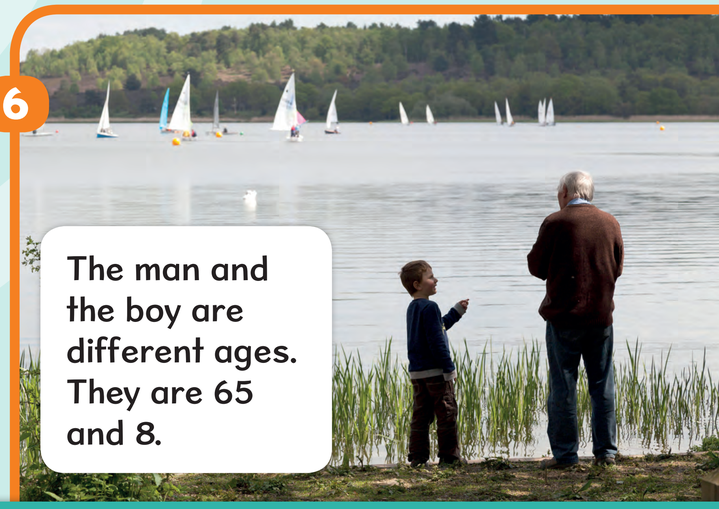

The man and the boy are different ages. They are 65 and 8.

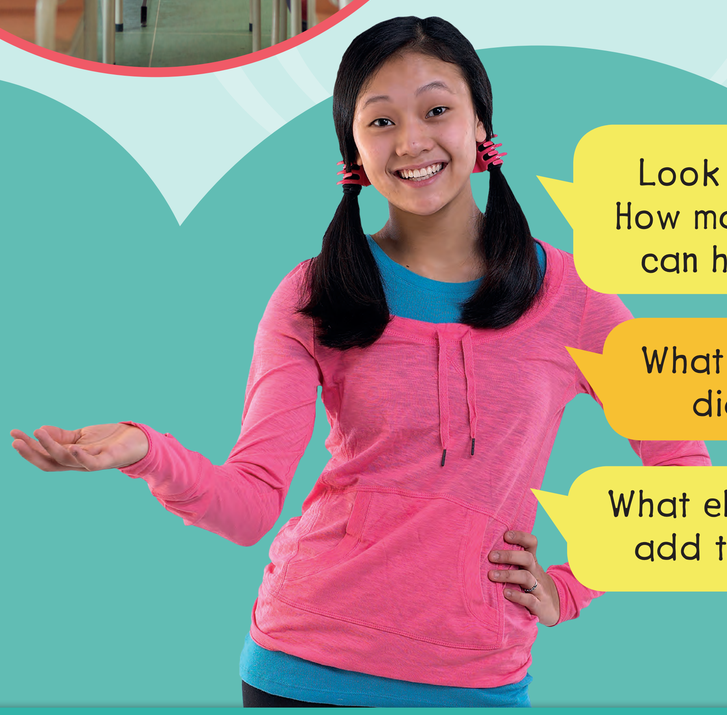

Look at 4. How many hours can he play?

What type of math did you use?

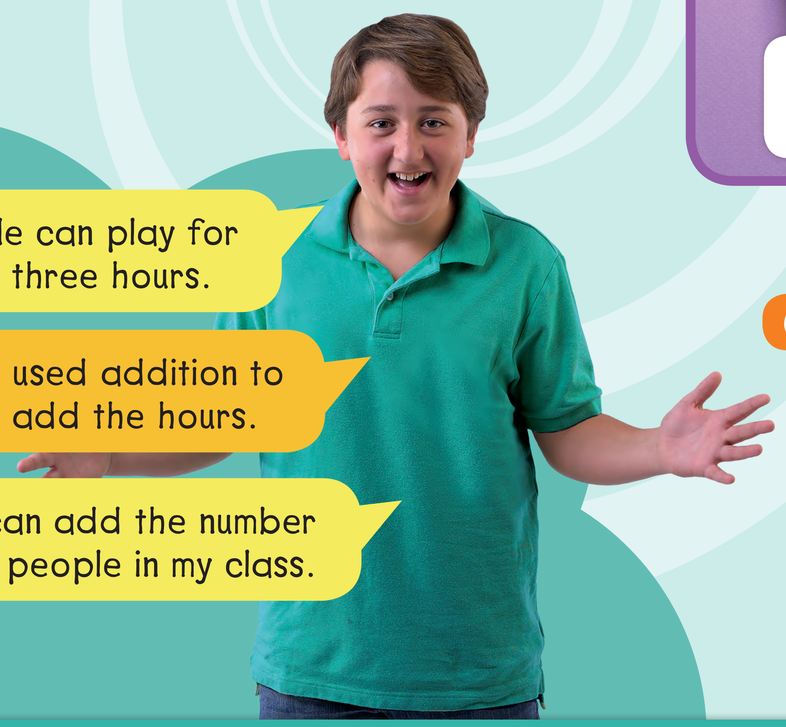

What else can you add together?

He can play for three hours.

I used addition to add the hours.

I can add the number of people in my class.

www.oup.com/elt © Oxford University Press 2016

OXFORD UNIVERSITY PRESS